23 AUG 2013
EASTERN UNIVERSITY, SRI LANKA

EASTERN UNIVERSITY, SRI LANKA

DEPARTMENT OF MATHEMATICS

THIRD YEAR EXAMINATION IN SCIENCE (2010/2011)

FIRST SEMESTER (Mar/April, 2013)

CS 351 PRACTICAL WORKS ON CS301

PROPER

Answer all Questions **Time: 2 Hours**

1.

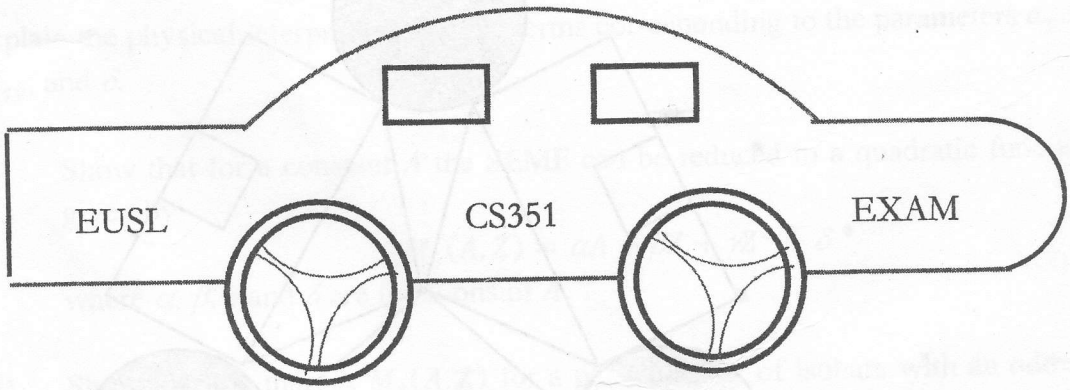

Draw the following car using DDA Line drawing and Midpoint circle Algorithms;

(If you press the enter key, the car will be moved from left to right direction)

[50 Marks]

2.

i)

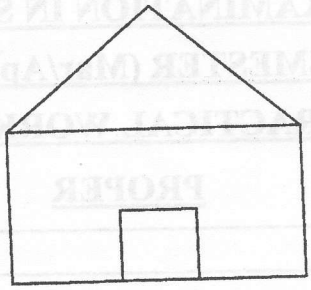

Using DDA line drawing algorithm constructs a picture as given b w.

ii)

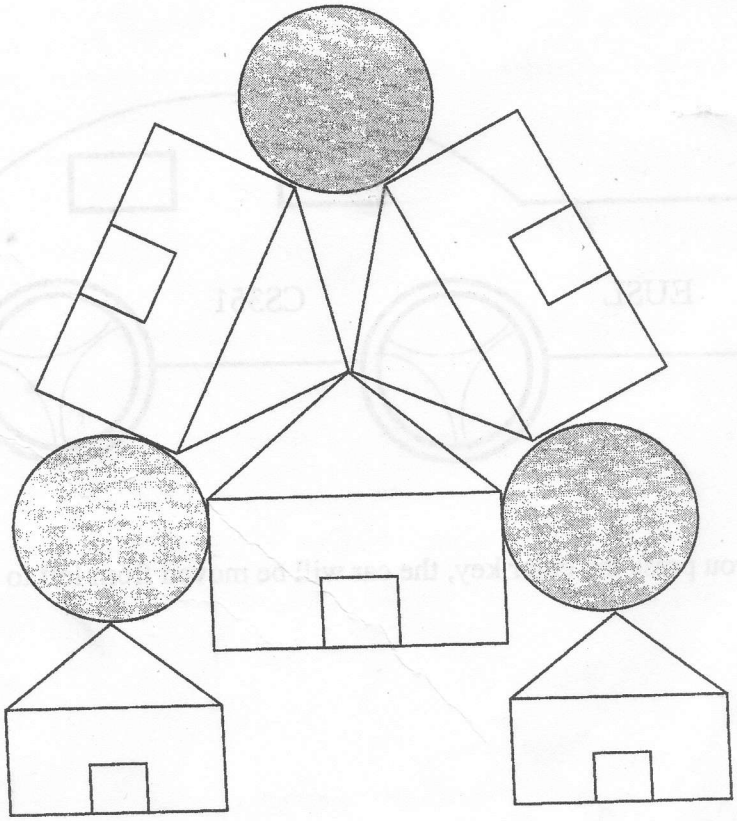

Apply 2D transformation to draw the picture given as below.

[50 Marks]